Tellen en omcirkelen

Naam: _____ Datum: _____

Tel de plaatjes in elk vak. Omcirkel het juiste getal.

1

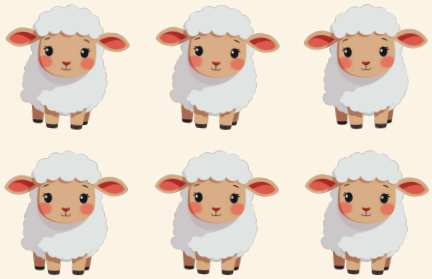

3 6 7

2

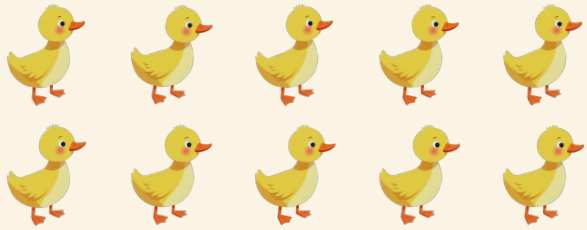

7 8 10

3

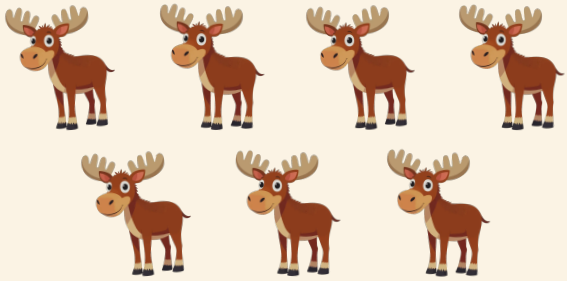

4 7 10

4

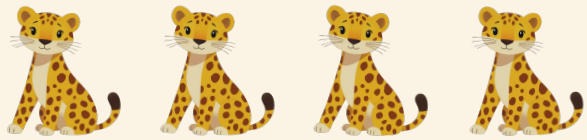

5 4 6

5

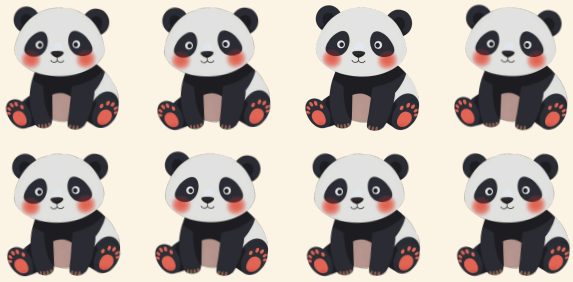

9 6 8

6

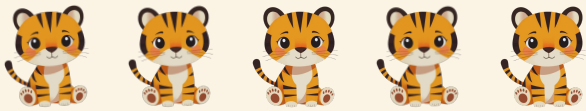

5 6 4