Oneven of even?

Naam: _____ Datum: _____

Maak paren! Als er één overblijft, is het getal oneven.

1

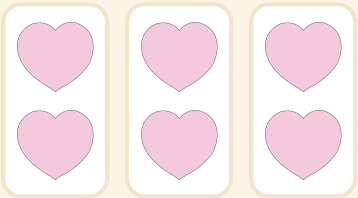

6 → oneven even

2

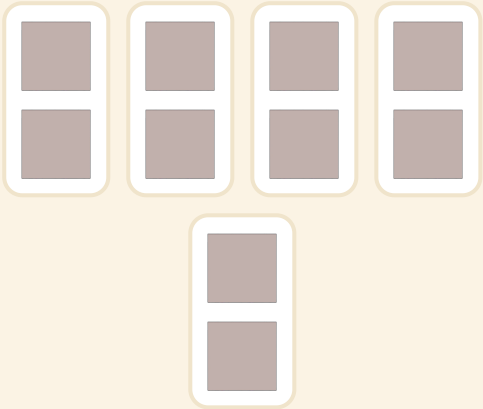

10 → oneven even

3

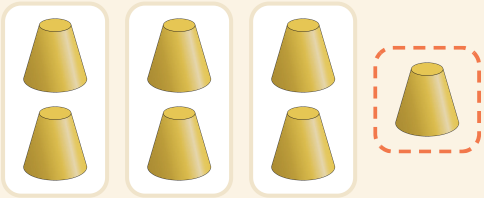

7 → oneven even

4

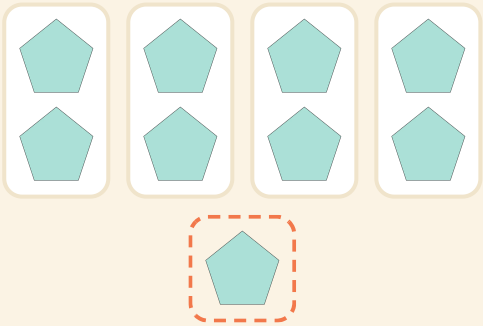

9 → oneven even