Gøy Addisjon

Legg sammen tallene og skriv svarene dine!

1. 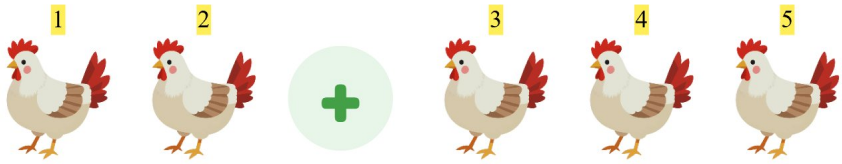

2 + 3 = 5

2. 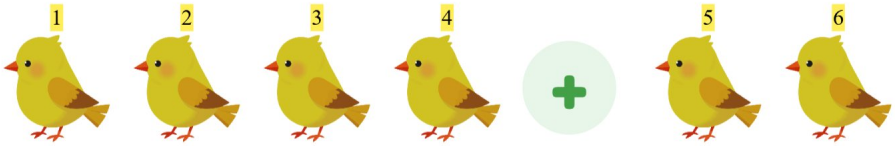

4 + 2 = 6

3. 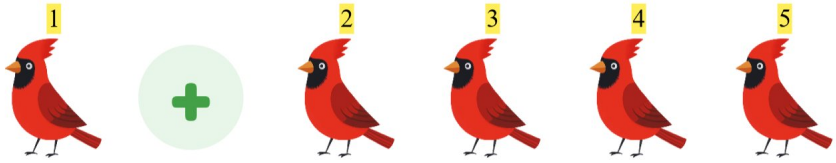

1 + 4 = 5

4. 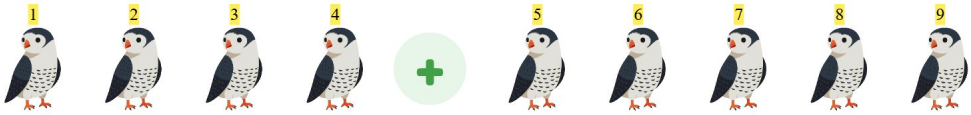

4 + 5 = 9

5. 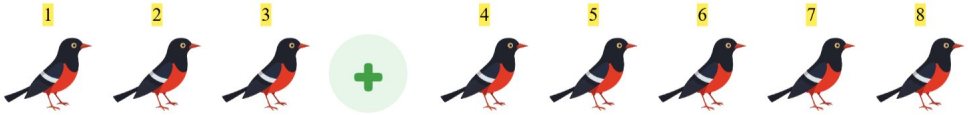

3 + 5 = 8

6. 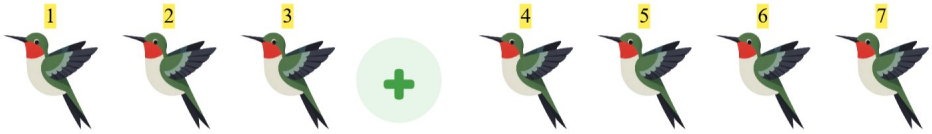

3 + 4 = 7

Made with LessonCraftStudio.com