Gøy Addisjon

Finn det manglende tallet for å fullføre addisjonen!

1. 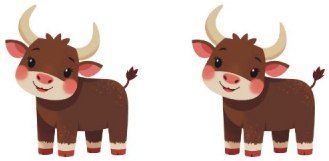 + ___ = 4

2. 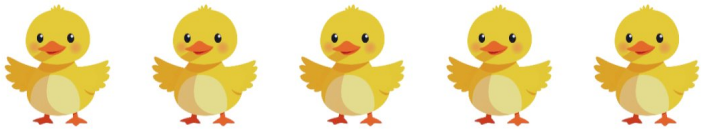 + ___ = 6

3. 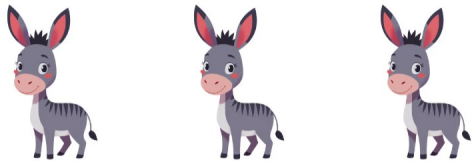 + ___ = 6

4. 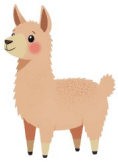 + ___ = 3

5. 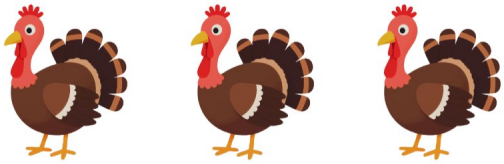 + ___ = 5

6. 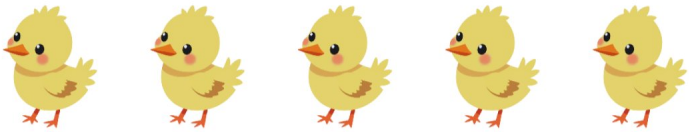 + ___ = 8

Made with LessonCraftStudio.com