Gøy Addisjon

Finn det manglende tallet for å fullføre addisjonen!

1. 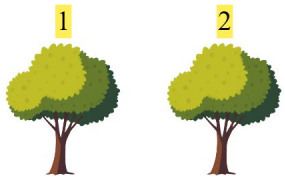

+ 2 = 4 | 2 + 2 = 4

2. 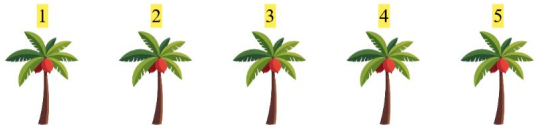

+ 5 = 10 | 5 + 5 = 10

3. 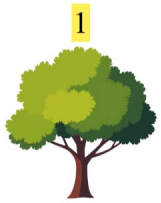

+ 3 = 4 | 1 + 3 = 4

4. 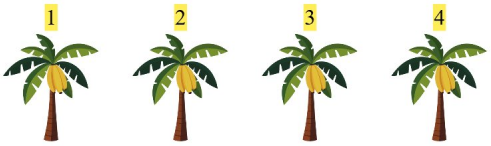

+ 4 = 8 | 4 + 4 = 8

5. 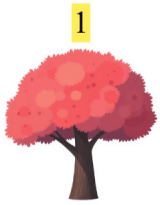

+ 4 = 5 | 1 + 4 = 5

6. 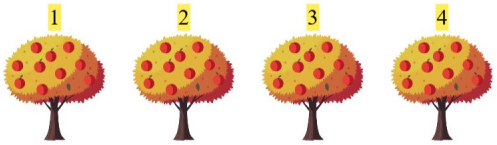

+ 3 = 7 | 4 + 3 = 7

Made with LessonCraftStudio.com