Brøkvenner

Navn: _____ Dato: _____

Tegn en strek fra hvert bilde til brøken sin.

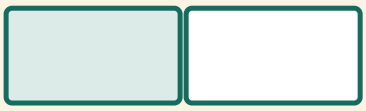

$\frac{2}{3}$

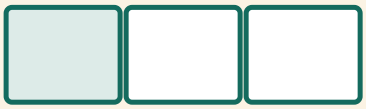

$\frac{3}{4}$

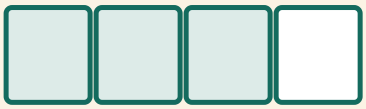

$\frac{1}{2}$

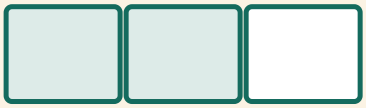

$\frac{1}{3}$