Hvilken brøk?

Navn: _____ Dato: _____

Skriv brøken de fargelagte delene viser.

1

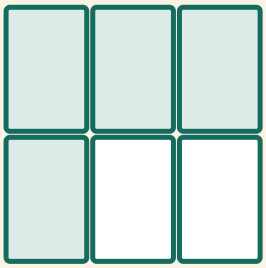

2

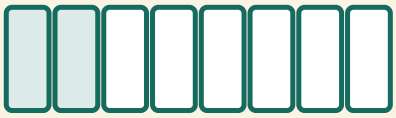

3

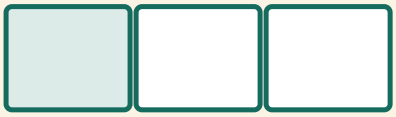

4

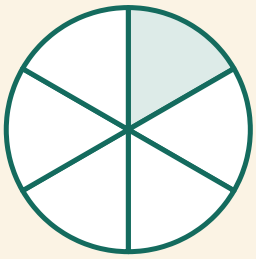