Tredeler og firedeler

Navn: _____ Dato: _____

Fargelegg brøkdelen av hver figur.

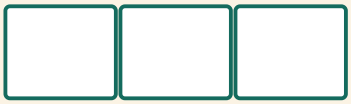

1

$\frac{2}{3}$ →

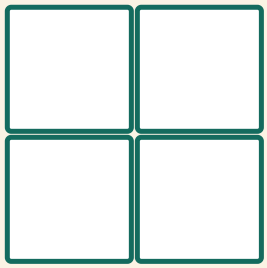

2

$\frac{2}{4}$ →

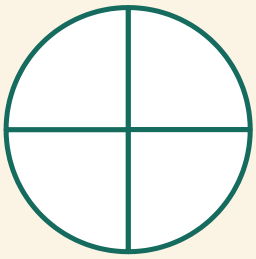

3

$\frac{1}{4}$ →

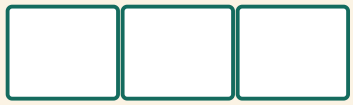

4

$\frac{1}{3}$ →