Del likt

Navn: _____ Dato: _____

Del haugen likt i kurvene. Skriv hvor mange hver får.

1

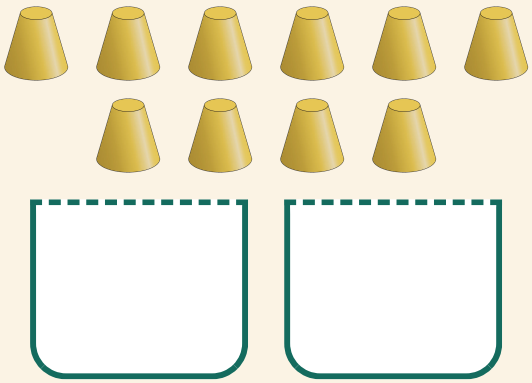

10 ÷ 2 = ☐

2

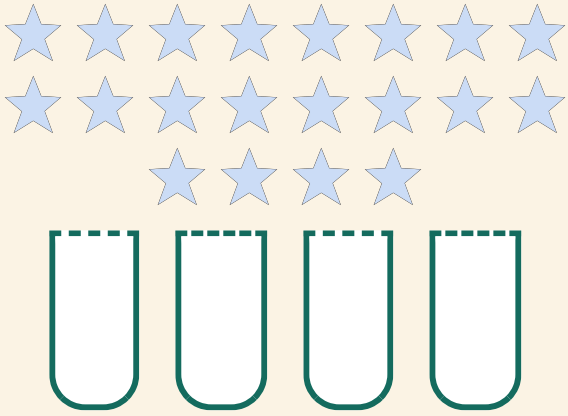

20 ÷ 4 = ☐

3

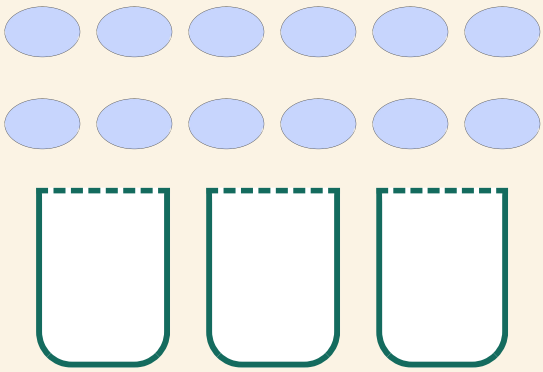

12 ÷ 3 = ☐

4

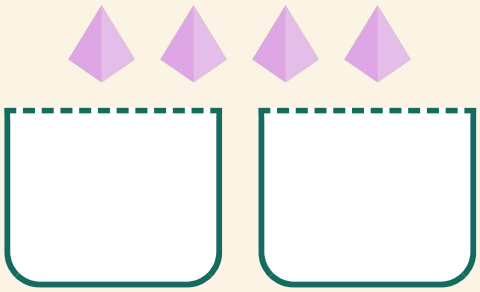

4 ÷ 2 = ☐