Faktoren som mangler

Navn: _____ Dato: _____

Se på rutenettet. Skriv faktoren som mangler.

1

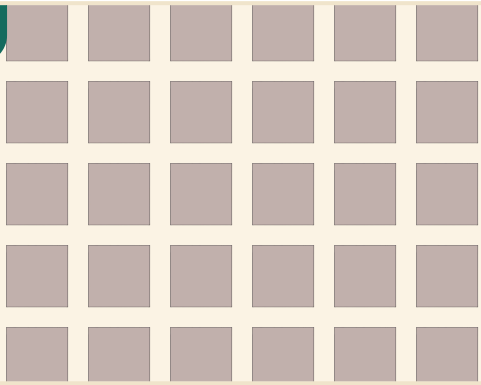

☐ × 6 = 30

2

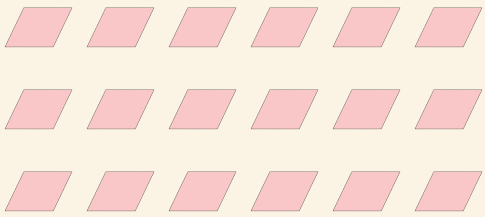

☐ × 6 = 18

3

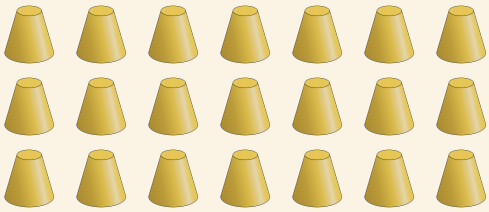

☐ × 7 = 21

4

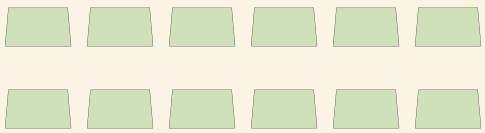

☐ × 6 = 12