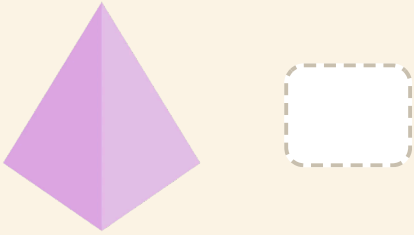


Tell flatene

Navn: _____ Dato: _____

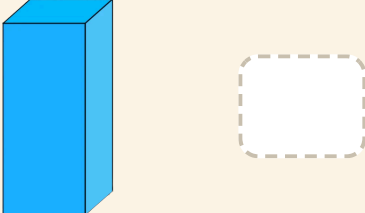
★ Skriv hvor mange flater hvert romlegeme har.

1



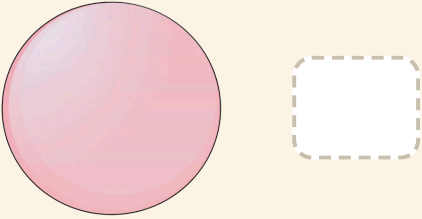
A purple pyramid is shown next to a dashed square box for counting its faces.

2




A blue rectangular prism is shown next to a dashed square box for counting its faces.

3



A red sphere is shown next to a dashed square box for counting its faces.

4



A purple cube is shown next to a dashed square box for counting its faces.