Hvor mange speillinjer?

Navn: _____ Dato: _____

Skriv hvor mange speillinjer hver figur har.

1

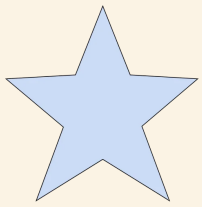

2

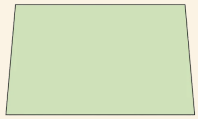

3

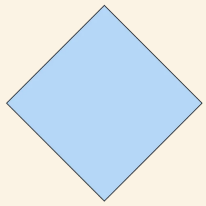

4

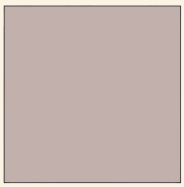

5

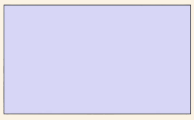

6

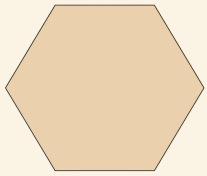