


Halv hva?

Navn: _____ Dato: _____

★ Les hver klokke. Sett ring rundt tiden som passer.


1



12:00 11:00 12:30

The clock face shows the hour hand pointing to 11 and the minute hand pointing to 12.


2



12:00 1:30 1:00

The clock face shows both the hour and minute hands pointing to 12.


3



9:00 9:30 10:30

The clock face shows the hour hand pointing to 9 and the minute hand pointing to 6.

4



8:30 7:00 8:00

The clock face shows the hour hand pointing to 7 and the minute hand pointing to 12.