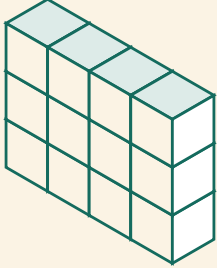


Klosstårn

Navn: _____ Dato: _____

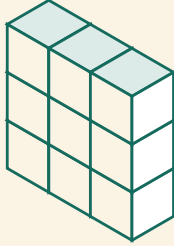
★ Tell alle klossene i hvert tårn. Skriv summen.

1



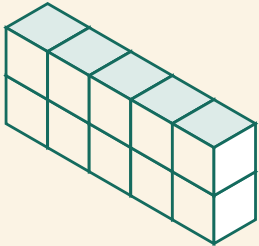
A 3x4 tower of blocks, consisting of 12 blocks in total. To the right of the tower is a dashed rectangular box for writing the sum.

2



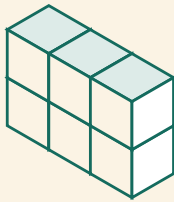
A 3x3 tower of blocks, consisting of 9 blocks in total. To the right of the tower is a dashed rectangular box for writing the sum.

3



A 3x5 tower of blocks, consisting of 15 blocks in total. To the right of the tower is a dashed rectangular box for writing the sum.

4



A 3x3 tower of blocks, consisting of 9 blocks in total. To the right of the tower is a dashed rectangular box for writing the sum.