Skattejakt

Følg sporene og finn skatten!

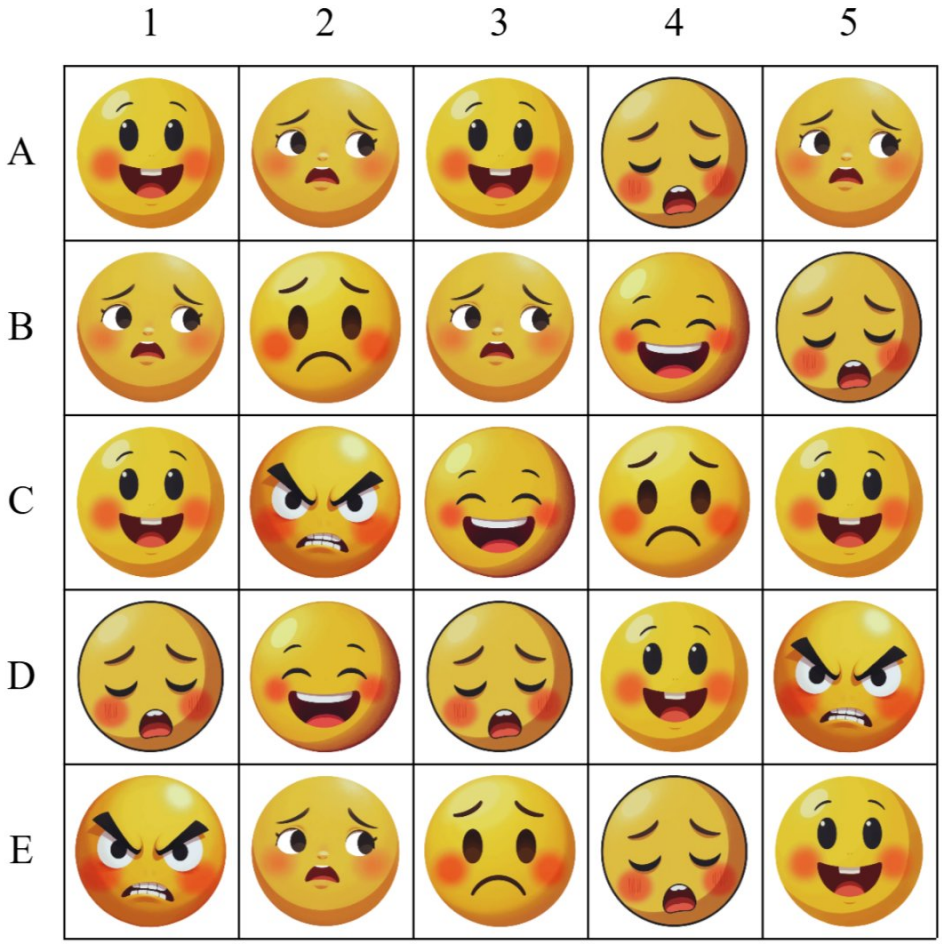

Start ved C5.
Flytt sørover 2 ruter.
Flytt nordover 3 ruter.
Flytt sørover 3 ruter.
Flytt nordover 3 ruter Hvor er skatten?

Made with LessonCraftStudio.com