Skattejakt

Følg sporene og finn skatten!

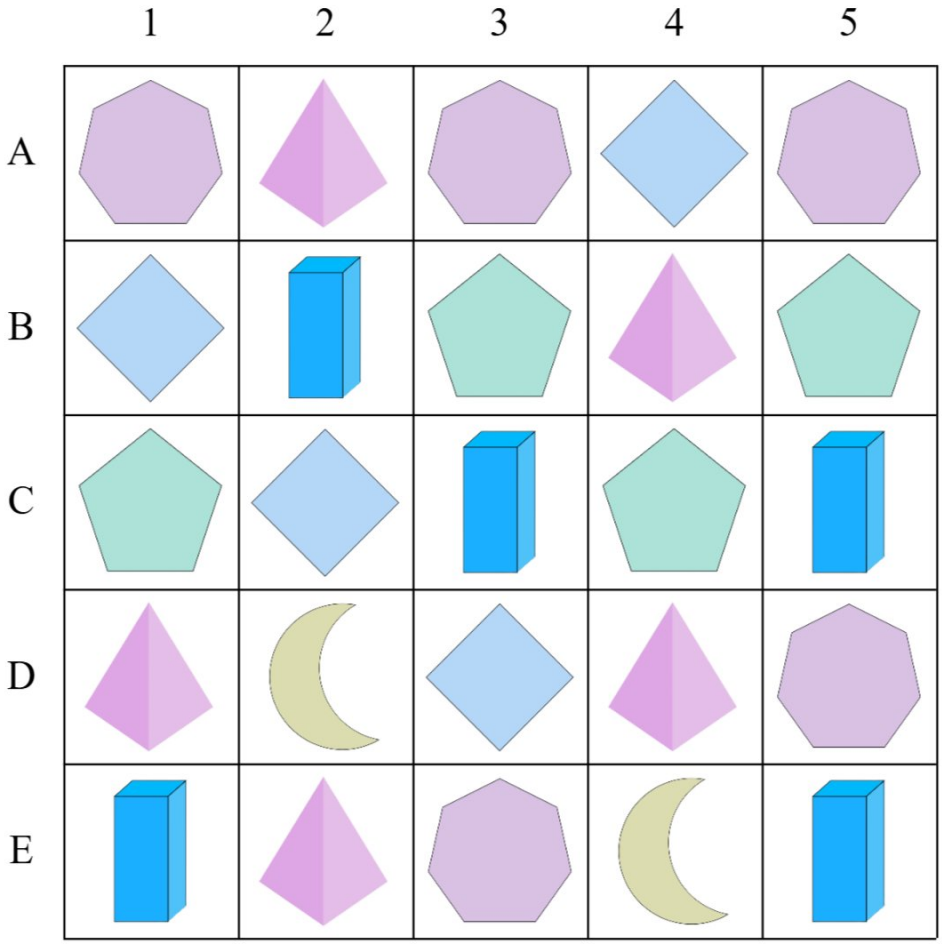

Start ved C1.
Flytt østover 2 ruter.
Flytt vestover 2 ruter.
Flytt nordover 2 ruter.
Flytt sørover 2 ruter Hvor er skatten?

Made with LessonCraftStudio.com