Skattejakt

Følg sporene og finn skatten!

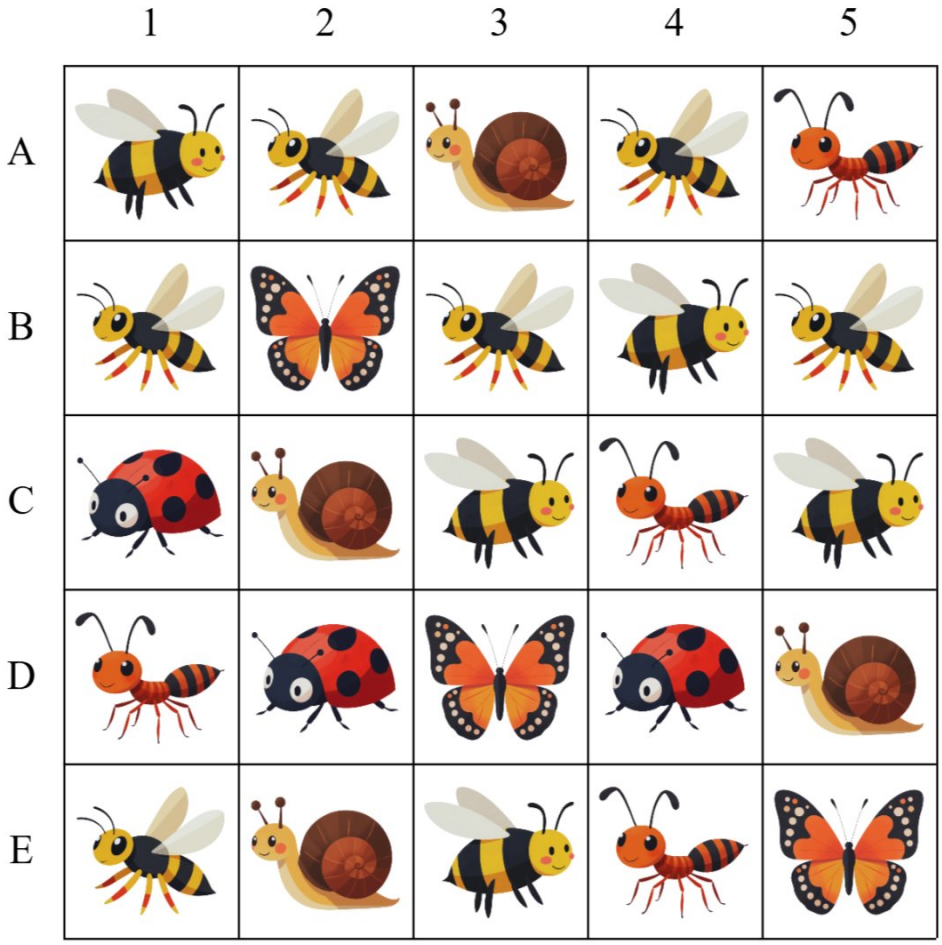

Start ved A5.
Flytt vestover 3 ruter.
Flytt østover 1 rute.
Flytt vestover 1 rute.
Flytt østover 3 ruter Hvor er skatten?

Made with LessonCraftStudio.com