Skattejakt

Følg sporene og finn skatten!

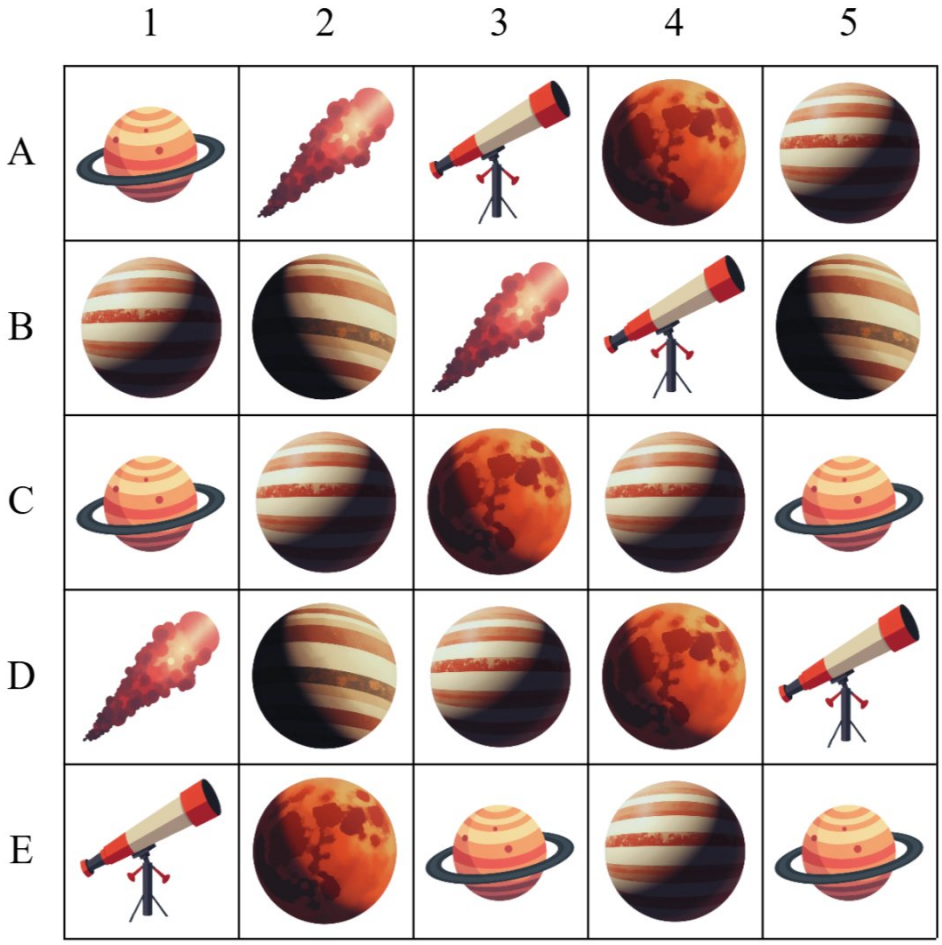

Start ved B2.
Flytt østover 3 ruter.
Flytt sørover 2 ruter.
Flytt vestover 2 ruter.
Flytt nordover 1 rute Hvor er skatten?

Made with LessonCraftStudio.com