Skattejakt

Følg sporene og finn skatten!

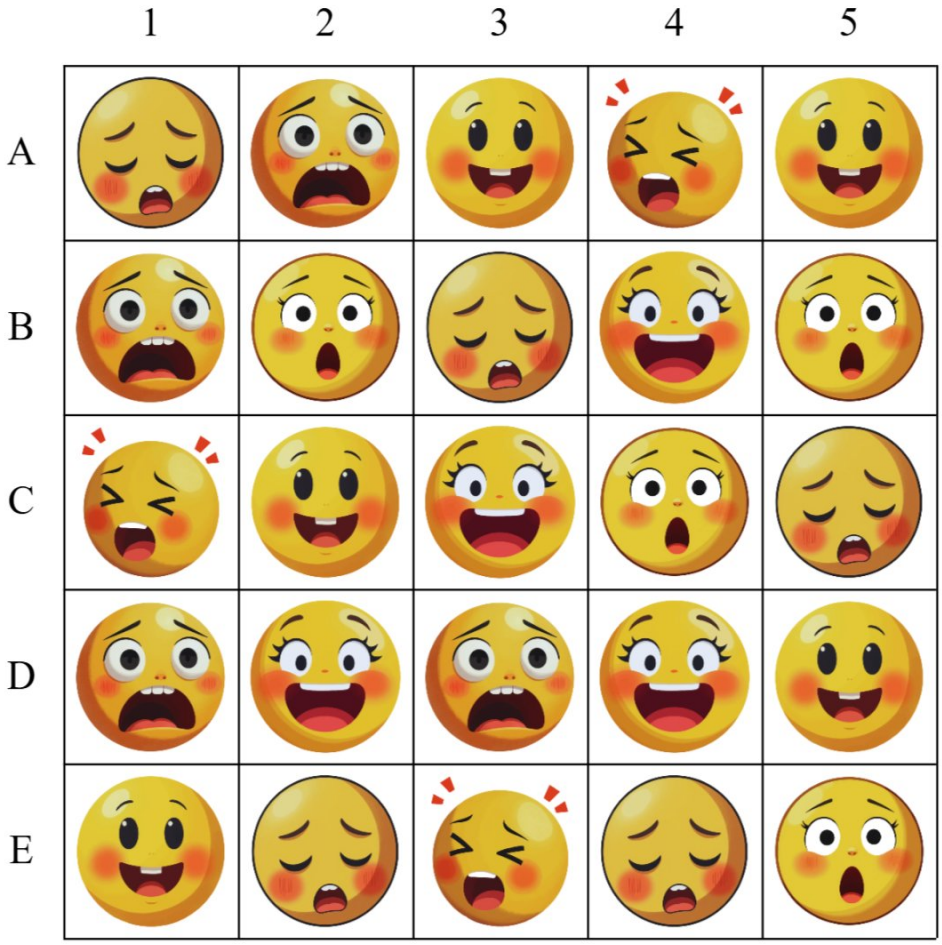

Start ved B4.
Flytt til venstre 3 ruter.
Flytt ned 3 ruter.
Flytt til høyre 3 ruter.
Flytt til venstre 2 ruter Hvor er skatten?

Made with LessonCraftStudio.com