Skattejakt

Følg sporene og finn skatten!

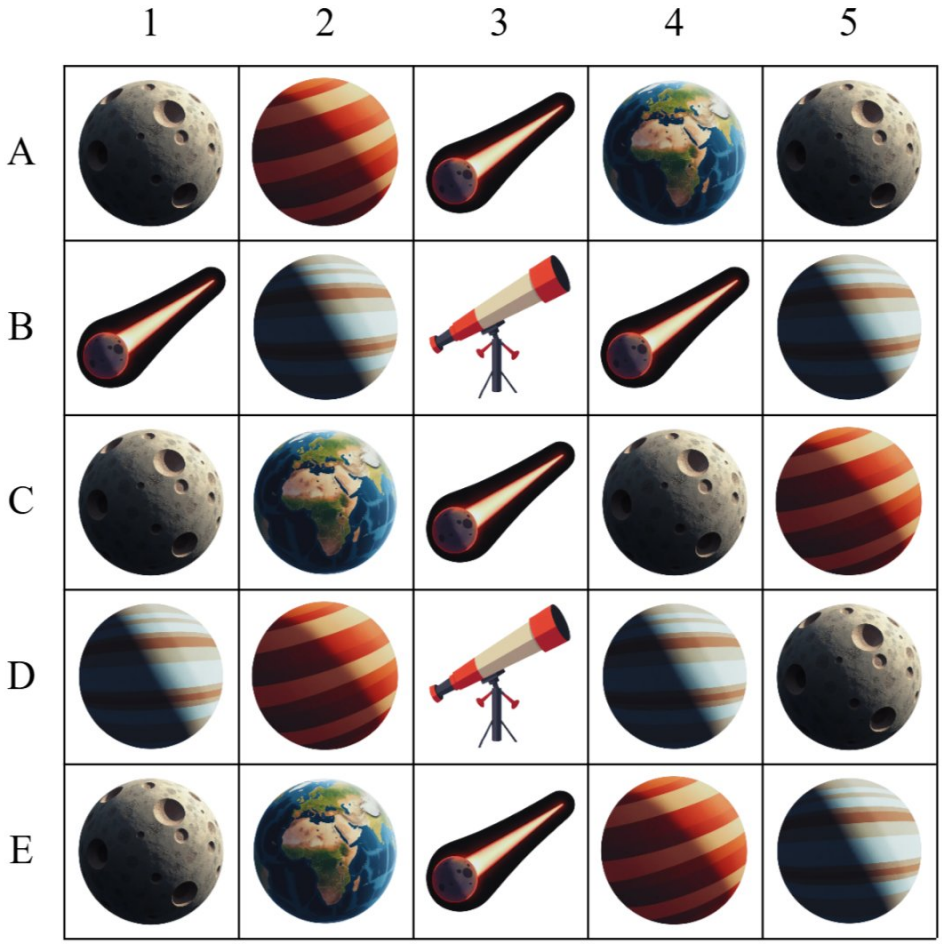

Start ved B3.
Flytt ned 1 rute.
Flytt opp 2 ruter.
Flytt ned 3 ruter.
Flytt ned 1 rute Hvor er skatten?

Made with LessonCraftStudio.com