Skattejakt

Følg sporene og finn skatten!

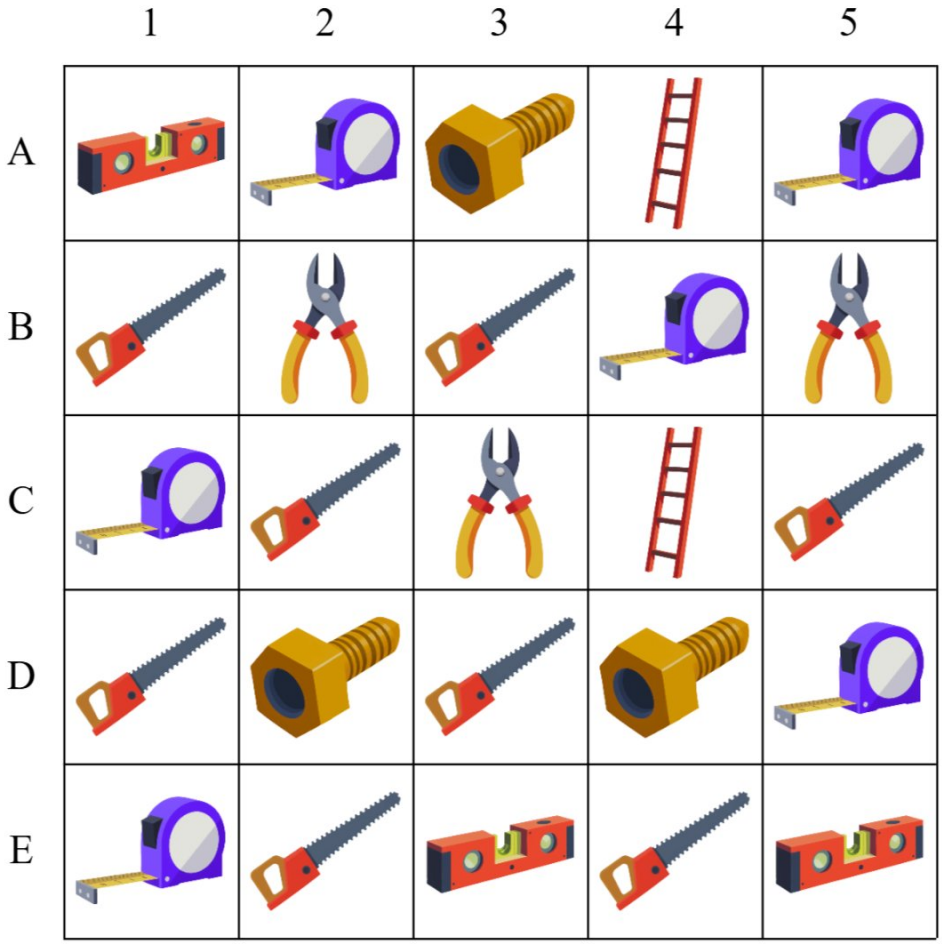

Start ved C1.
Flytt opp 1 rute.
Flytt ned 3 ruter.
Flytt opp 1 rute.
Flytt til høyre 2 ruter Hvor er skatten?

Made with LessonCraftStudio.com