Maior, menor ou igual?

Nome: _____ Data: _____

Compare os dois grupos. Circule o símbolo certo.

1

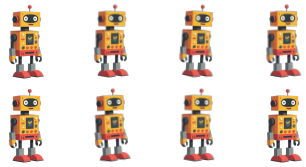

> = <

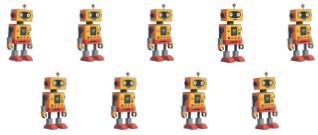

2

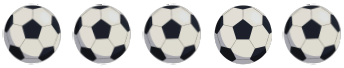

> < =

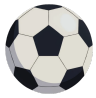

3

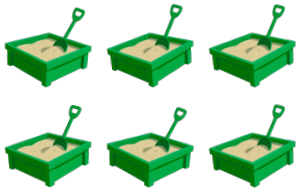

< = >

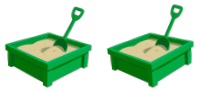

4

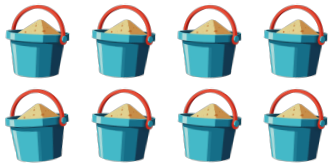

> = <

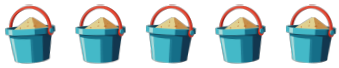