Ache o inteiro

Nome: _____ Data: _____

A barra pequena é uma parte. Circule a barra que mostra o INTEIRO.

1

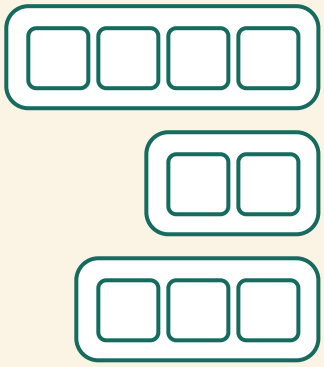

$\frac{1}{3}$

2

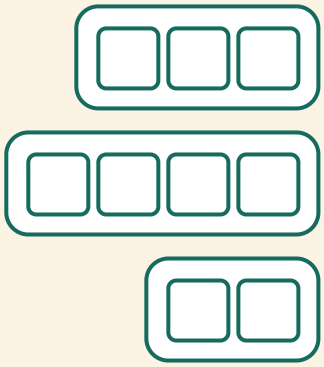

$\frac{1}{3}$

3

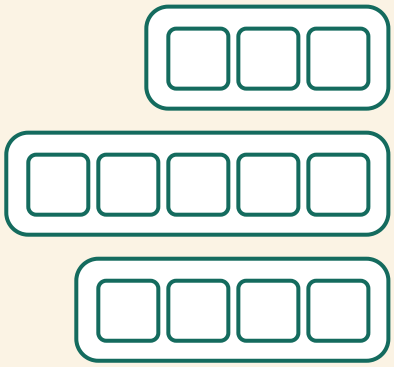

$\frac{1}{4}$