Metade e metade

Nome: _____ Data: _____

Pinte uma metade de cada forma.

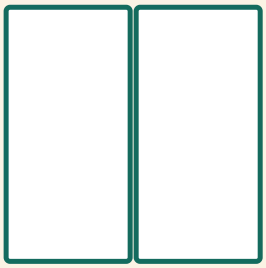

1

$\frac{1}{2}$ →

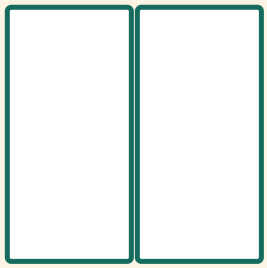

2

$\frac{1}{2}$ →

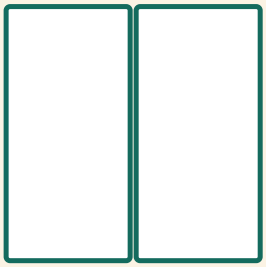

3

$\frac{1}{2}$ →

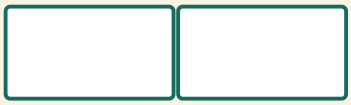

4

$\frac{1}{2}$ →