# Pinte a fração

Nome: _____ Data: _____

Pinte o número certo de partes para mostrar cada fração.

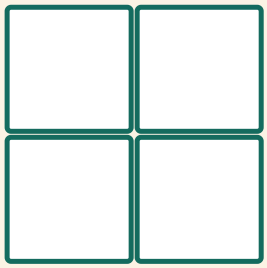

1

$\frac{1}{4}$ →

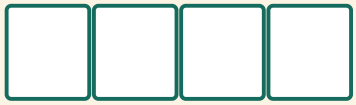

2

$\frac{3}{4}$ →

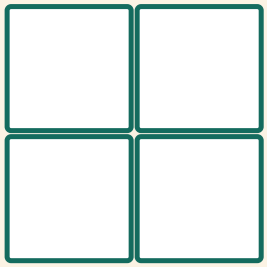

3

$\frac{2}{4}$ →

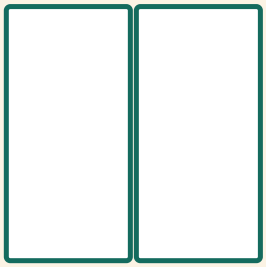

4

$\frac{1}{2}$ →