Partes iguais

Nome: _____ Data: _____

Circule cada forma dividida em partes IGUAIS.

1

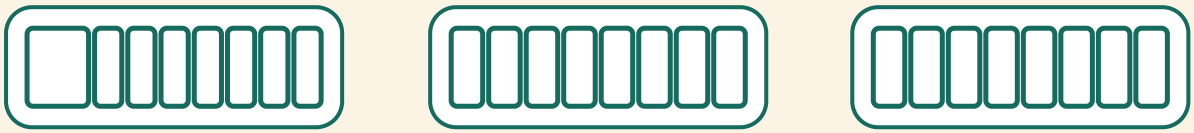

2

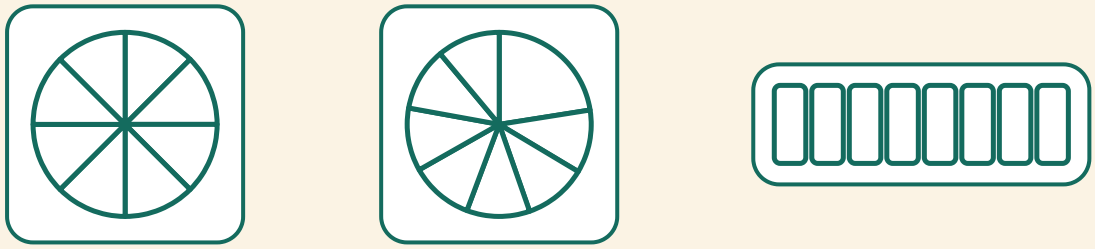

3

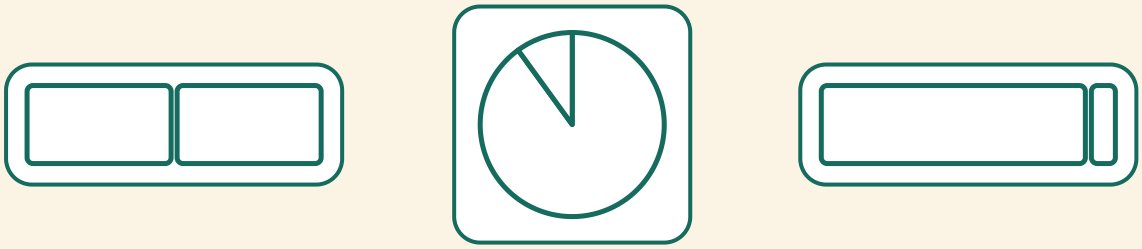

4

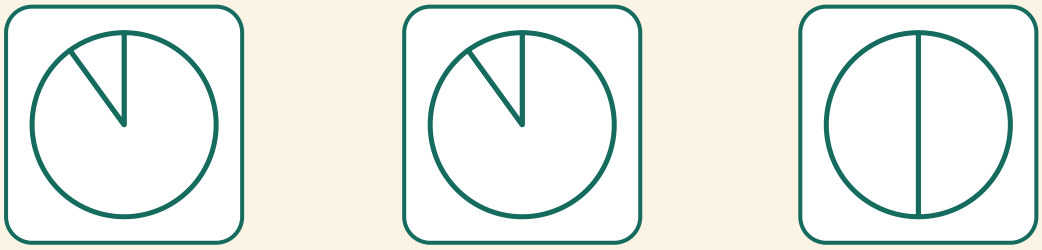