Reparta o conjunto

Nome: _____ Data: _____

Circule a fração das figuras. Escreva quanto isso dá.

1

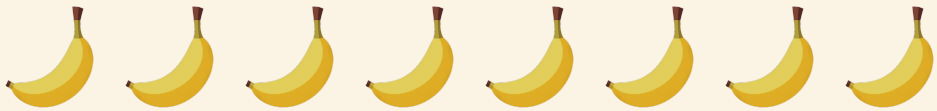

$\frac{1}{4}$

2

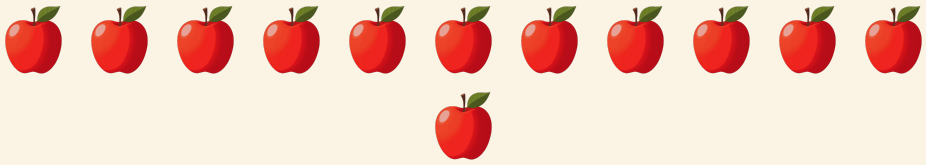

$\frac{1}{4}$

3

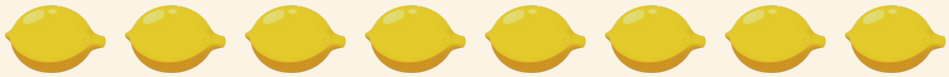

$\frac{1}{4}$

4

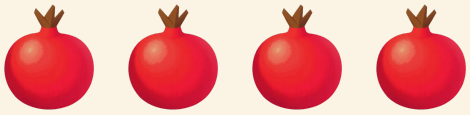

$\frac{1}{2}$