Nomeie a fração

Nome: _____ Data: _____

Escreva a fração que as partes pintadas mostram.

1

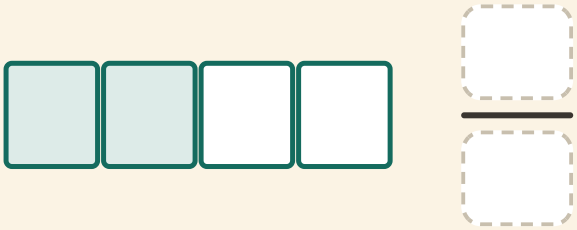

2

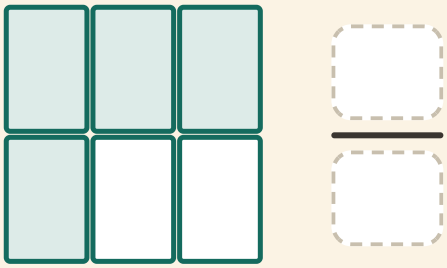

3

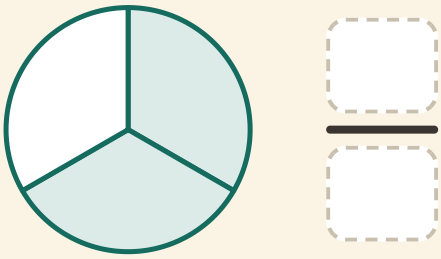

4

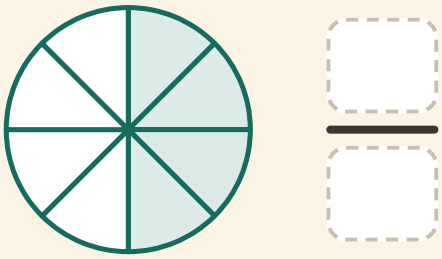