Ache a figura espelhada

Nome: _____ Data: _____

Circule a figura que é igual dos dois lados.

1

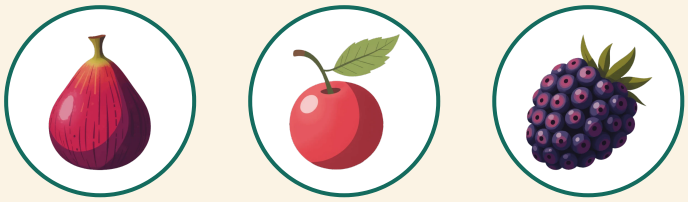

2

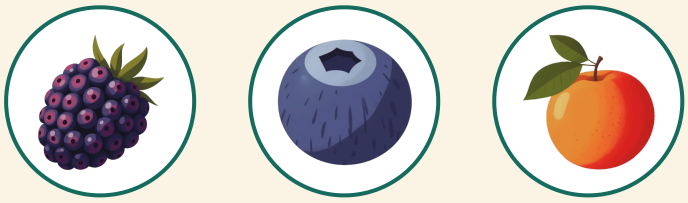

3

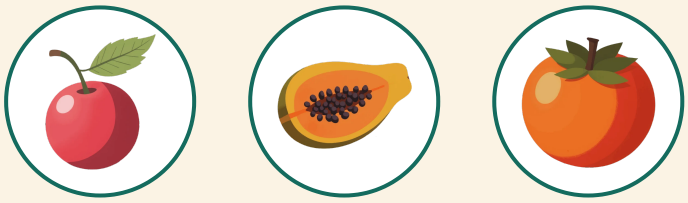

4

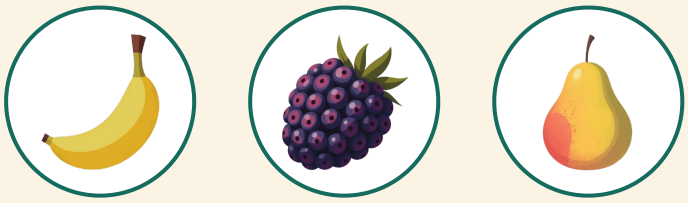

5

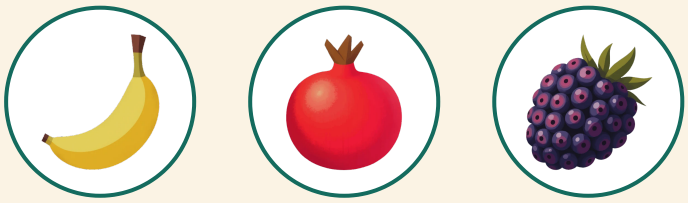