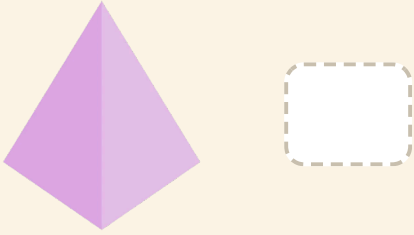


# Conte as faces

Nome: \_\_\_\_\_ Data: \_\_\_\_\_

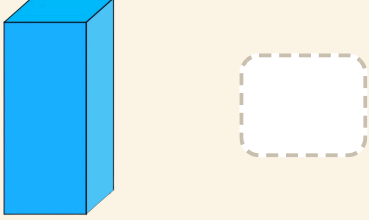
★ Escreva quantas faces planas cada sólido tem.

1



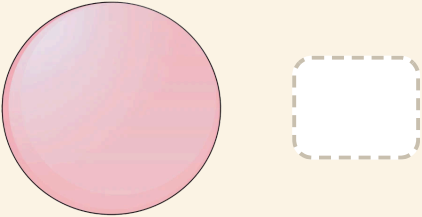
A purple pyramid is shown next to a dashed square box for writing the number of faces.

2




A blue rectangular prism is shown next to a dashed square box for writing the number of faces.

3



A pink sphere is shown next to a dashed square box for writing the number of faces.

4



A purple cube is shown next to a dashed square box for writing the number of faces.