Conte as arestas

Nome: _____ Data: _____

Escreva quantas arestas cada sólido tem.

1

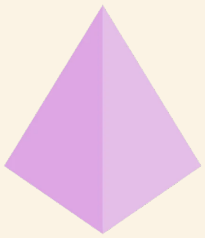

2

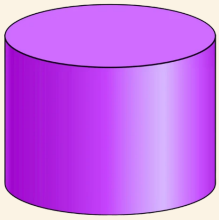

3

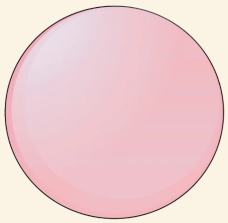

4

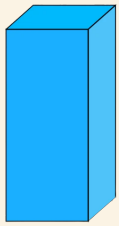