Quantas linhas de espelho?

Nome: _____ Data: _____

Escreva quantas linhas de espelho cada forma tem.

1

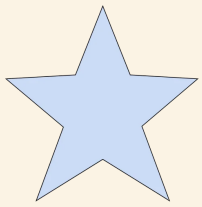

2

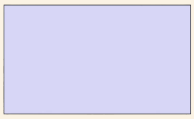

3

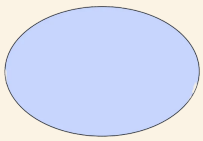

4

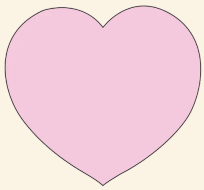

5

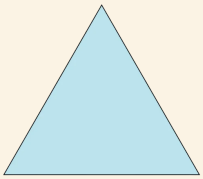

6

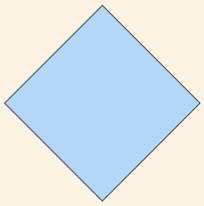