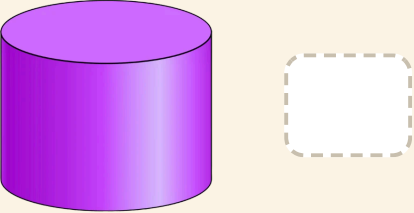


# Conte as faces

Nome: \_\_\_\_\_ Data: \_\_\_\_\_

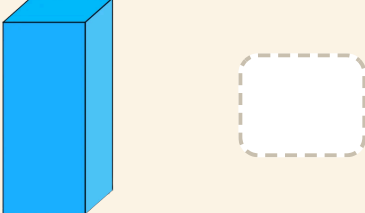
★ Escreva quantas faces planas cada sólido tem.

1




A purple cylinder is shown next to a dashed square box for writing the number of flat faces.

2



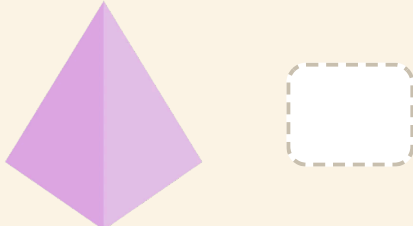
A blue rectangular prism is shown next to a dashed square box for writing the number of flat faces.

3



A blue cube is shown next to a dashed square box for writing the number of flat faces.

4



A purple pyramid is shown next to a dashed square box for writing the number of flat faces.