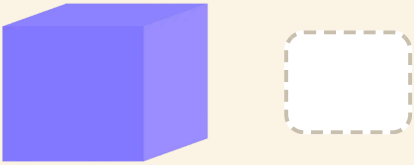


Conte as arestas

Nome: _____ Data: _____

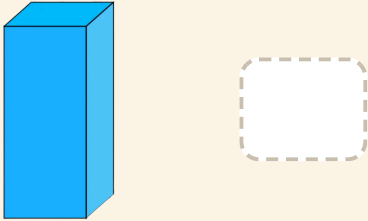
★ Escreva quantas arestas cada sólido tem.

1



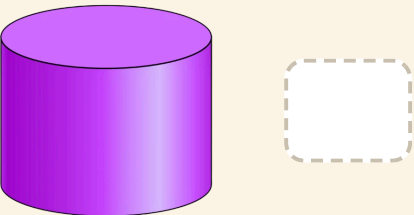
A purple cube is shown on the left. To its right is a dashed rectangular box intended for the student to write the number of edges of the cube.

2



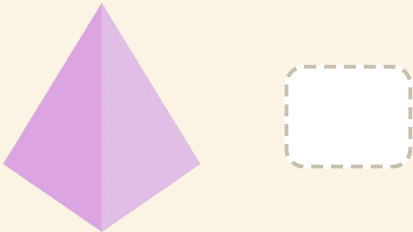
A blue rectangular prism is shown on the left. To its right is a dashed rectangular box intended for the student to write the number of edges of the prism.

3



A purple cylinder is shown on the left. To its right is a dashed rectangular box intended for the student to write the number of edges of the cylinder.

4



A purple pyramid is shown on the left. To its right is a dashed rectangular box intended for the student to write the number of edges of the pyramid.