Ande pela borda

Nome: _____ Data: _____

Conte as bordas unitárias ao redor de cada retângulo. Escreva o perímetro.

1

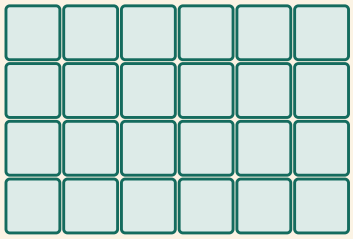

2

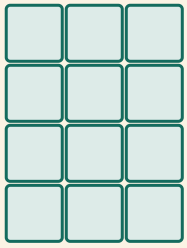

3

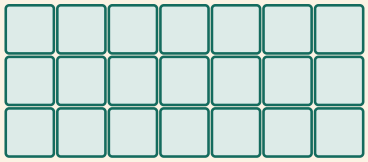

4

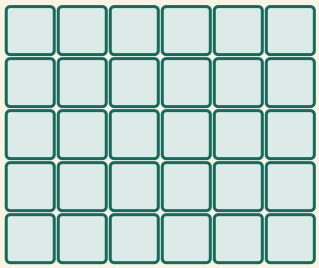