Conte os lados

Nome: _____ Data: _____

Conte os lados de cada forma. Escreva o número.

1

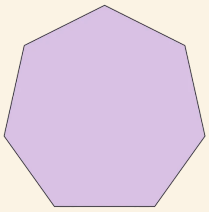

2

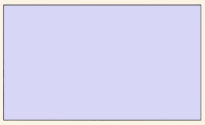

3

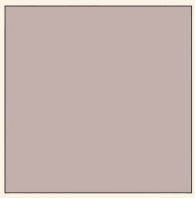

4

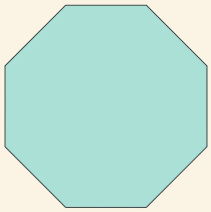

5

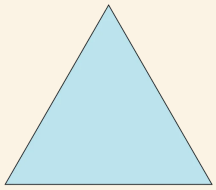

6

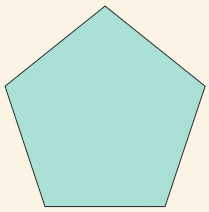