Torres de cubos

Nome: _____ Data: _____

Conte todos os cubos de cada torre. Escreva o total.

1

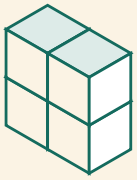

2

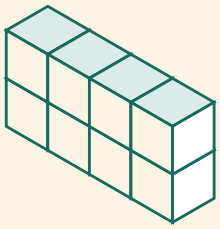

3

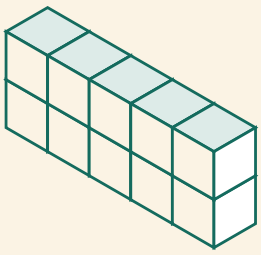

4

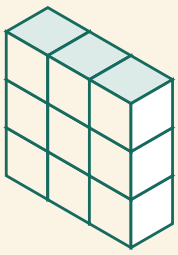