Reparta com justiça

Nome: _____ Data: _____

Reparta a pilha igualmente nos cestos. Escreva quanto cada um recebe.

1

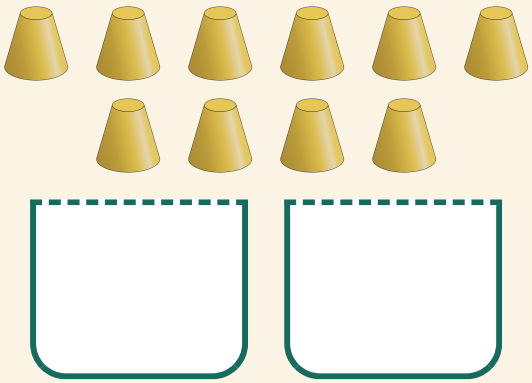

10 ÷ 2 = ☐

2

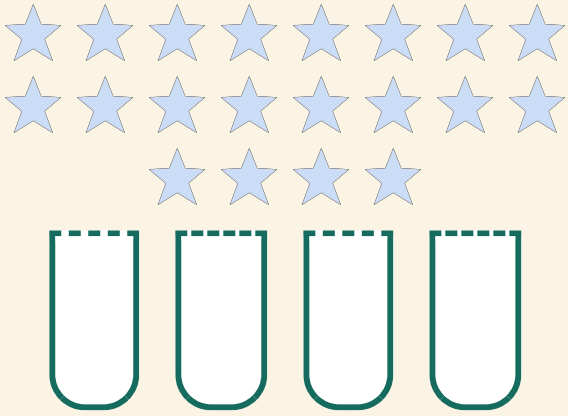

20 ÷ 4 = ☐

3

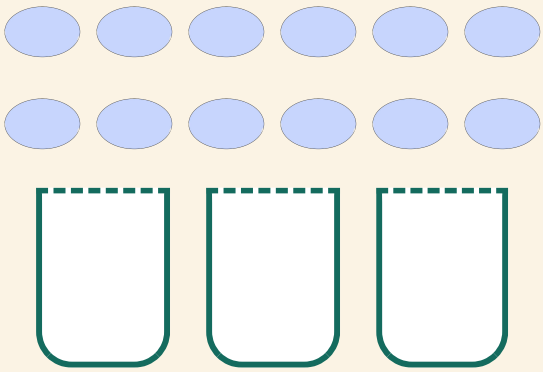

12 ÷ 3 = ☐

4

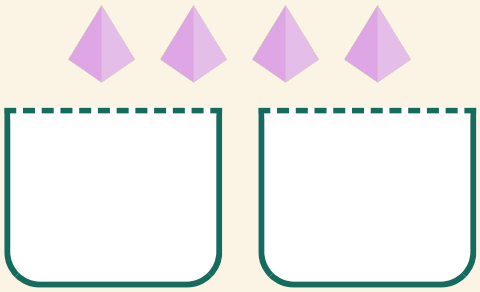

4 ÷ 2 = ☐