Conte as fileiras

Nome: _____ Data: _____

Conte as fileiras de figuras. Escreva quantas há no total.

1

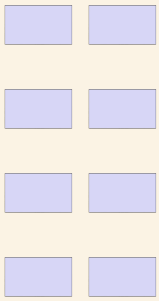

2

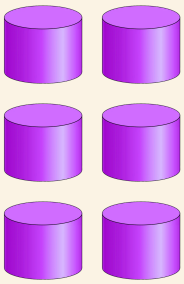

3

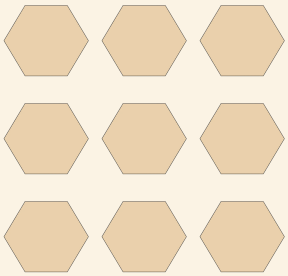

4

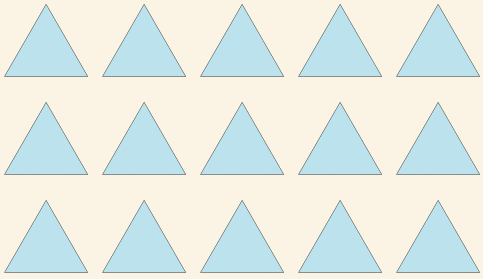