Divida em partes

Nome: _____ Data: _____

Reparta a pilha igualmente nos cestos. Escreva quanto cada um recebe.

1

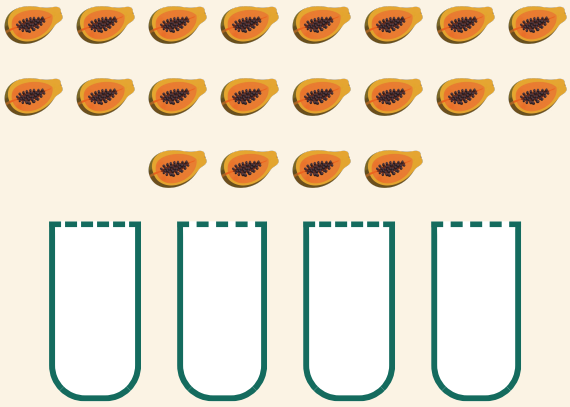

20 ÷ 4 = ☐

2

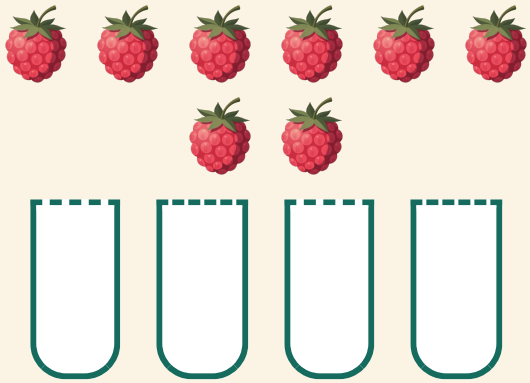

8 ÷ 4 = ☐

3

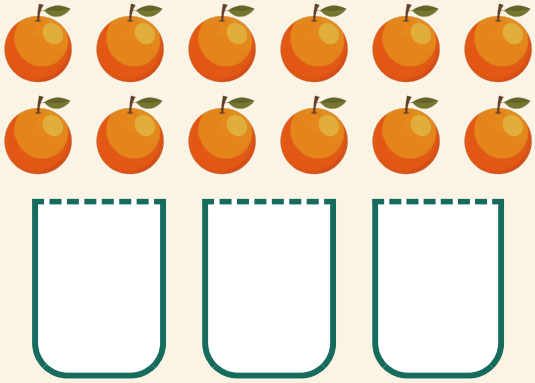

12 ÷ 3 = ☐

4

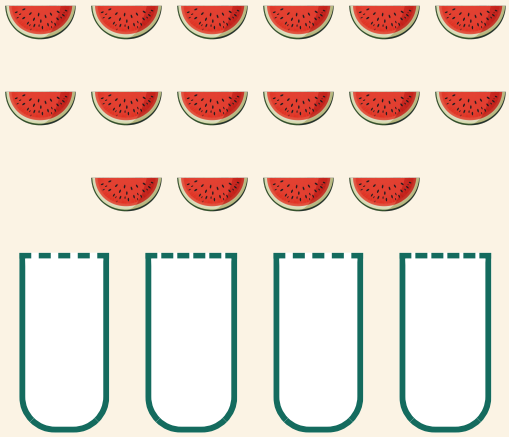

16 ÷ 4 = ☐