Adição no quadro de dez

Nome: _____ Data: _____

Conte as duas cores. Escreva a resposta da adição.

1

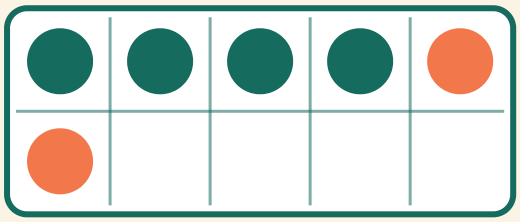

4 + 2 = ☐

2

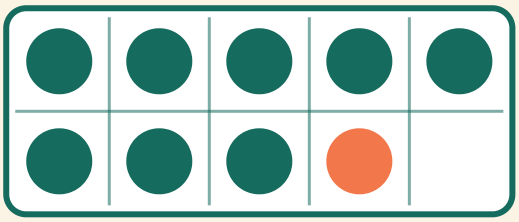

8 + 1 = ☐

3

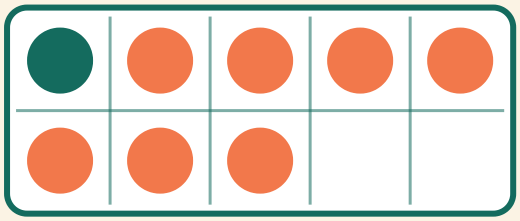

1 + 7 = ☐

4

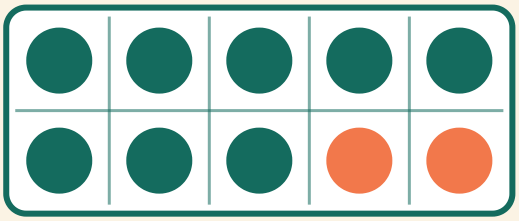

8 + 2 = ☐