


Dezenas e unidades


Nome: _____ Data: _____

★ Conte as dezenas e as unidades. Escreva o número.


1




A diagram showing 8 vertical rods, each representing a ten, and 7 individual units arranged in two columns of 3 and 4.




2




A diagram showing 6 vertical rods, each representing a ten, and 3 individual units arranged in a single column of 3.




3



A diagram showing 5 vertical rods, each representing a ten, and 1 individual unit.



4



A diagram showing 4 vertical rods, each representing a ten, and 1 individual unit.

