


Na hora certa

Nome: _____ Data: _____

★ Leia cada relógio. Circule a hora certa.


1



7:00 8:30 8:00

The clock shows the hour hand pointing to 7 and the minute hand pointing to 12.


2



3:00 3:30 2:00

The clock shows the hour hand pointing to 3 and the minute hand pointing to 12.


3



11:00 11:30 10:00

The clock shows the hour hand pointing to 10 and the minute hand pointing to 12.

4



12:00 12:30 11:00

The clock shows the hour hand pointing to 11 and the minute hand pointing to 12.