Hälften och hälften

Namn: _____ Datum: _____

Måla ena halvan av varje figur.

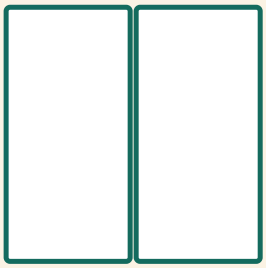

1

$\frac{1}{2}$ →

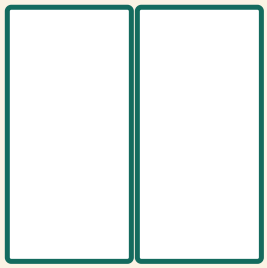

2

$\frac{1}{2}$ →

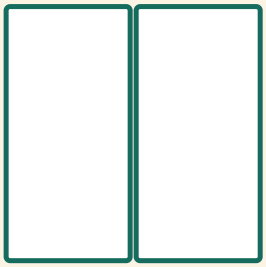

3

$\frac{1}{2}$ →

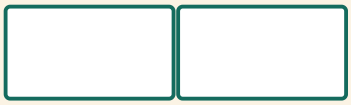

4

$\frac{1}{2}$ →