Tredjedelar, fjärdedelar

Namn: _____ Datum: _____

Måla delen av varje figur.

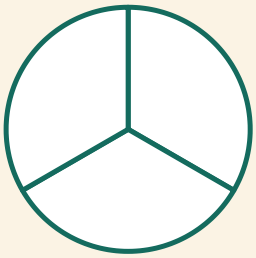

1

$\frac{2}{3}$ →

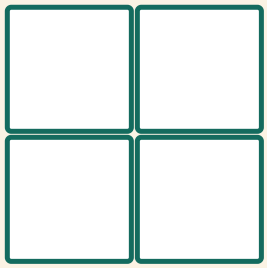

2

$\frac{1}{4}$ →

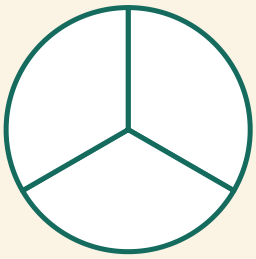

3

$\frac{1}{3}$ →

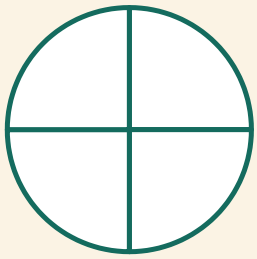

4

$\frac{2}{4}$ →