Vad heter delen?

Namn: _____ Datum: _____

Skriv delen som de färgade delarna visar.

1

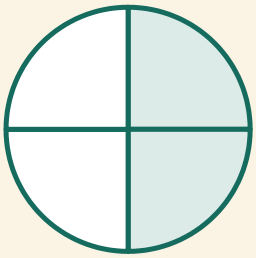

2

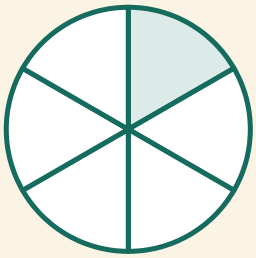

3

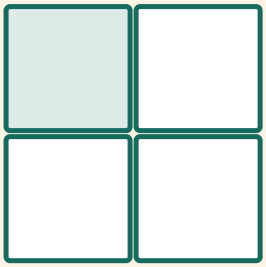

4

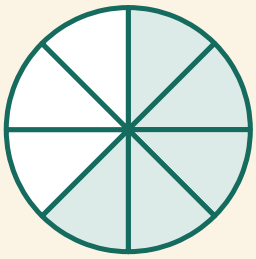