Hitta det hela

Namn: _____ Datum: _____

Den lilla stapeln är en del. Ringa in stapeln som visar det HELA.

1

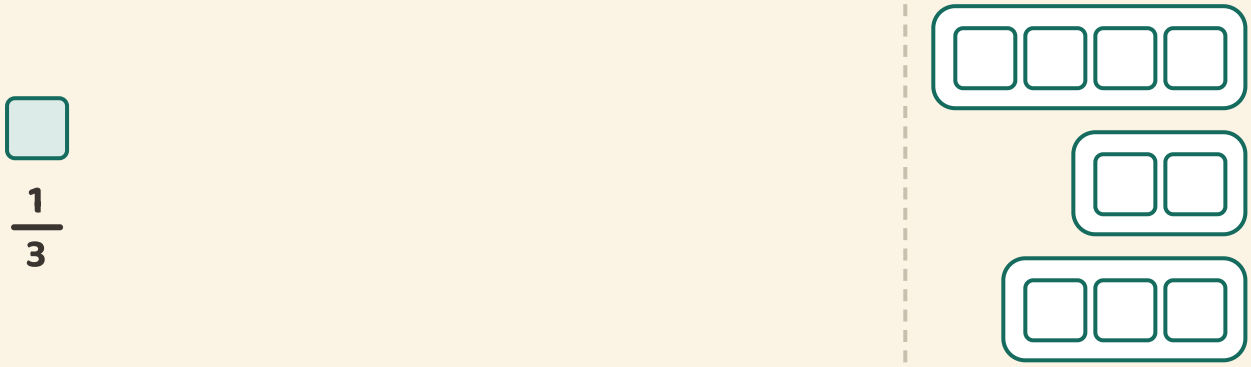

2

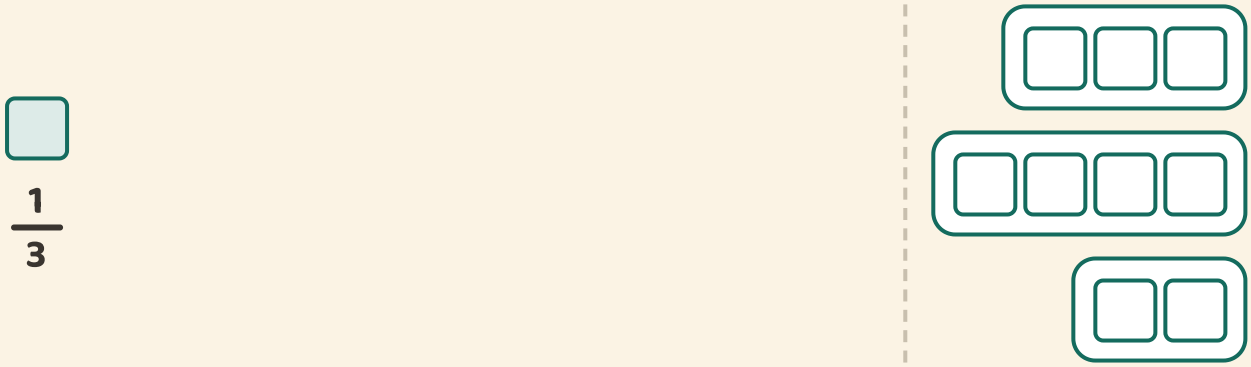

3

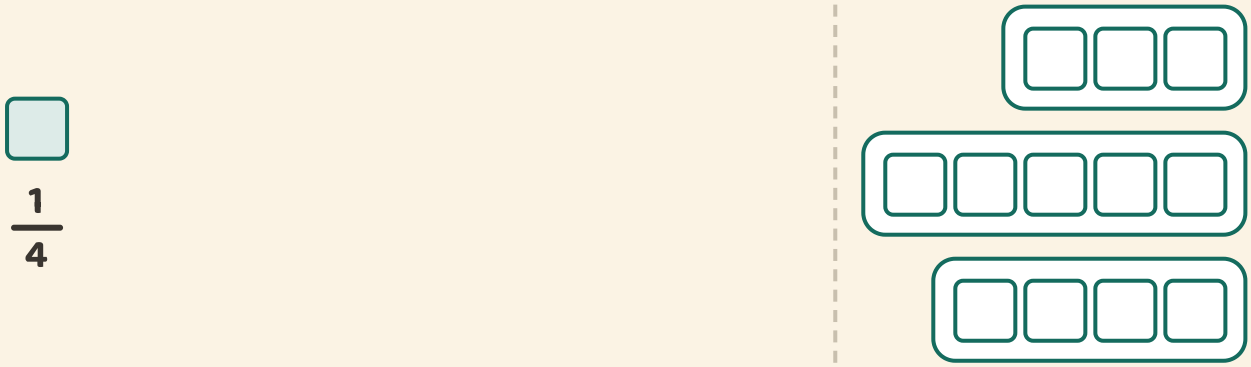