# Hur många spegellinjer?

Namn: _____ Datum: _____

Skriv hur många spegellinjer varje figur har.

1

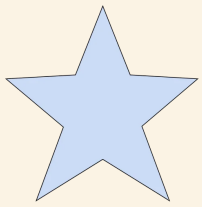

2

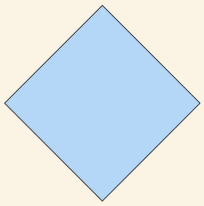

3

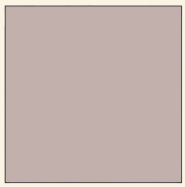

4

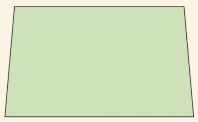

5

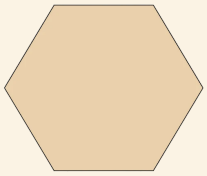

6

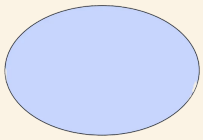