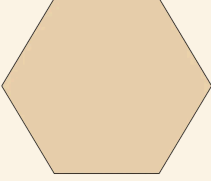


Räkna sidorna

Namn: _____ Datum: _____

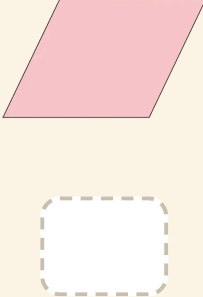
★ Räkna sidorna på varje figur. Skriv talet.

1



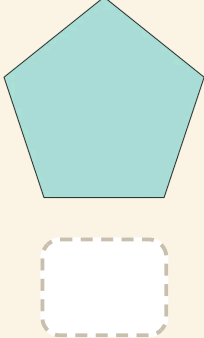
A brown hexagon is shown in the center. Below it is a dashed rectangular box for writing the number of sides.

2



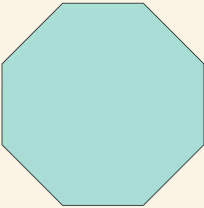
A pink parallelogram is shown in the center. Below it is a dashed rectangular box for writing the number of sides.

3



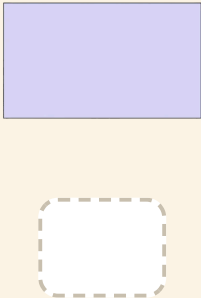
A teal pentagon is shown in the center. Below it is a dashed rectangular box for writing the number of sides.

4



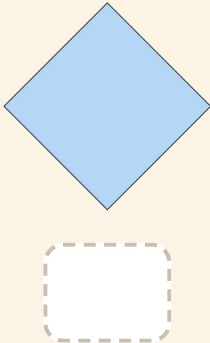
A teal octagon is shown in the center. Below it is a dashed rectangular box for writing the number of sides.

5



A purple rectangle is shown in the center. Below it is a dashed rectangular box for writing the number of sides.

6



A blue diamond is shown in the center. Below it is a dashed rectangular box for writing the number of sides.