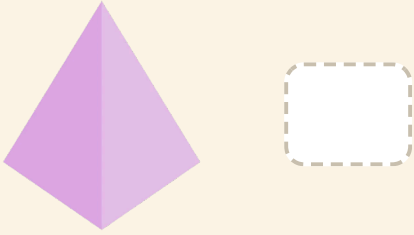


Räkna sidoytorna

Namn: _____ Datum: _____

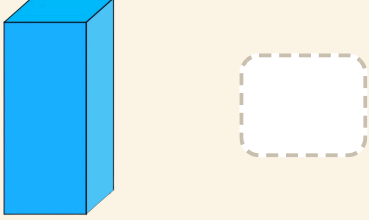
★ Skriv hur många plana sidor varje kropp har.

1



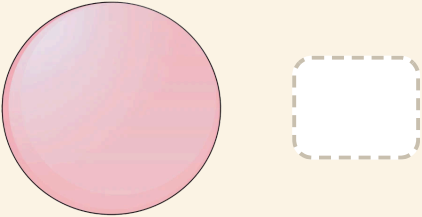
A purple pyramid is shown next to a dashed square outline, representing one of its flat faces.

2




A blue rectangular prism is shown next to a dashed square outline, representing one of its flat faces.

3



A red sphere is shown next to a dashed square outline, representing one of its flat faces.

4



A purple cube is shown next to a dashed square outline, representing one of its flat faces.